17. *Sečítej podle počtu kuliček.*

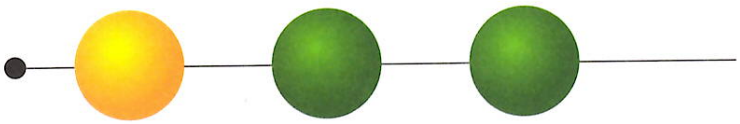

1 + 2 =

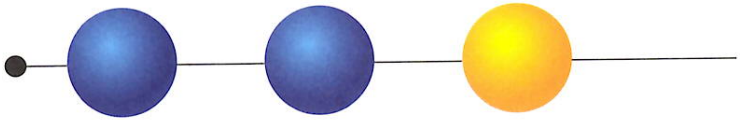

2 + 1 =

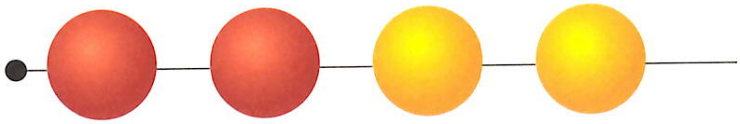

2 + 2 =

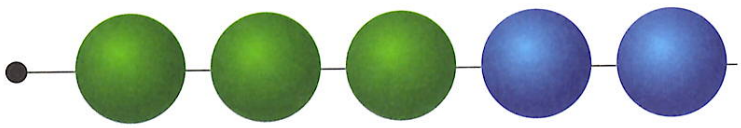

3 + 2 =

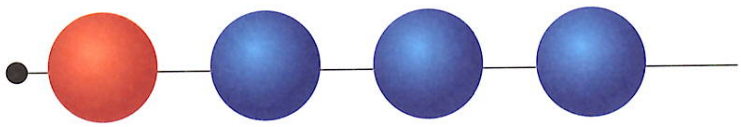

1 + 3 =

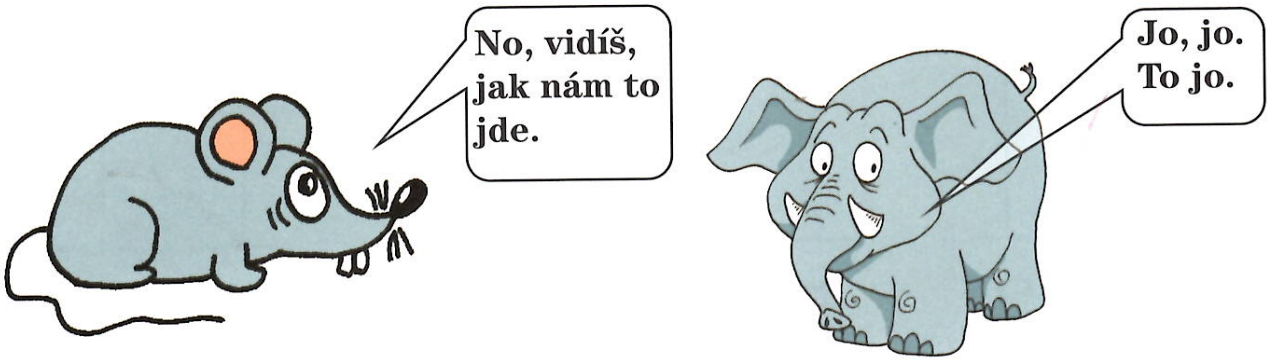